Name _____ Date _____

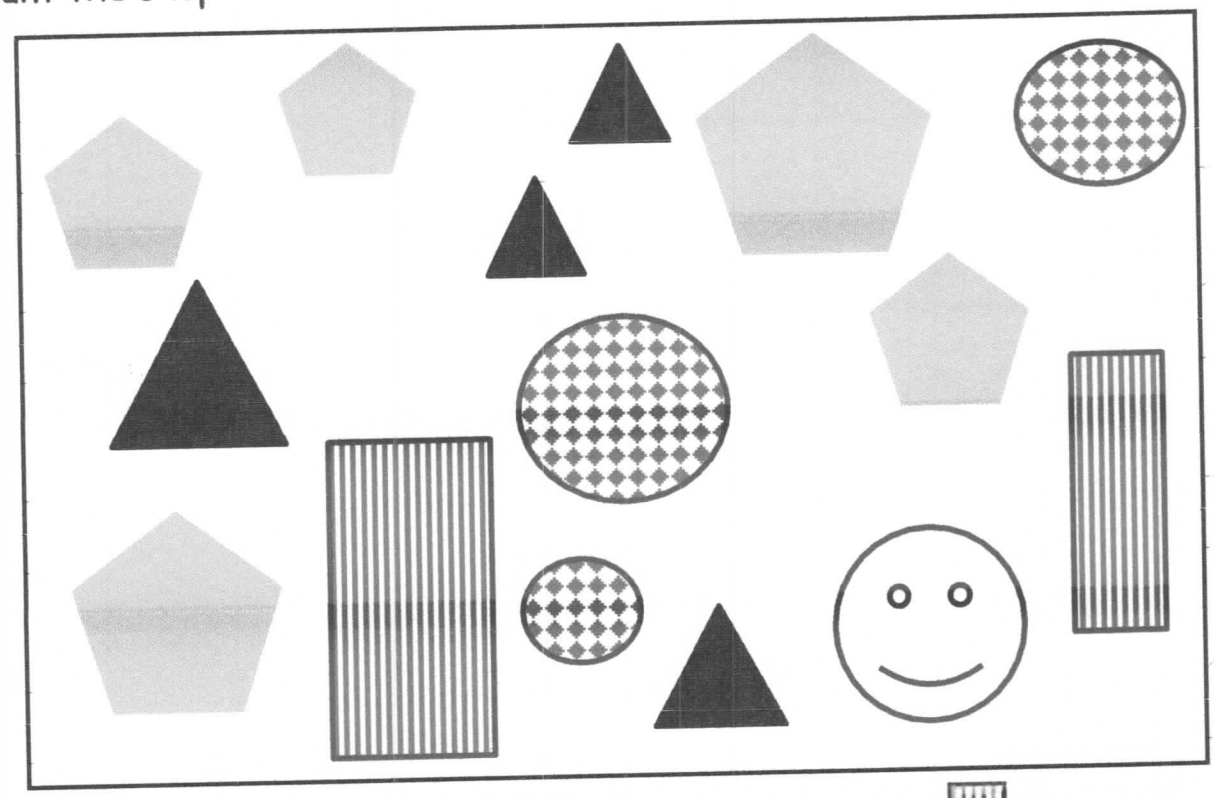

Count the shapes and write the numbers. Mark each shape as you count.

How many?

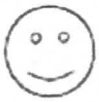 1 _____

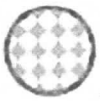 _____

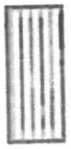 _____

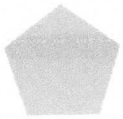 5 _____

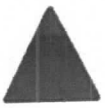 _____

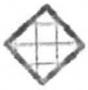 _____

Write the missing numbers:

0, 1, _____, 3, _____, _____

This work is licensed under a Creative Commons Attribution-NonCommercial-ShareAlike 3.0 Unported License